Name _____

4-2 Additional Practice

Graphing Rational Functions

Use long division to rewrite each rational function. Sketch the graph and identify the asymptotes.

1. $f(x) = \dfrac{2x}{x + 1}$

2. $f(x) = \dfrac{2x^2}{x^2 - 1}$

Identify the vertical and horizontal asymptotes of each rational function.

3. $f(x) = \dfrac{2x^2}{4x^2 - 1}$

4. $f(x) = \dfrac{2x^2 + 10x + 12}{x^2 - 9}$

Graph each function. Label all the horizontal and vertical asymptotes.

5. $f(x) = \dfrac{10x + 20}{10x^2 - 49x - 33}$

6. $f(x) = \dfrac{x^2 - 4x - 6}{2x^2 - 10x - 12}$

7. You start a business typing papers for students and spend \$3,500 on a computer and office furniture. You estimate additional costs at \$0.02 per page. Write a rational function to model the total average cost per page for the first year.

8. The graph of a rational function has vertical asymptotes at $x = -3$ and $x = 3$ and a horizontal asymptote at $y = 1$. Write a function that has those attributes. Then graph the function to verify that it is correct.

4-2 Additional Practice

Graphing Rational Functions

Use long division to rewrite each rational function. Sketch the graph and identify the asymptotes.

1.

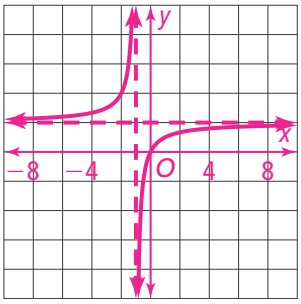

$f(x) = \frac{2x}{x+1}$ $f(x) = -\frac{2}{x+1} + 2$; $x = -1$; $y = 2$

2.

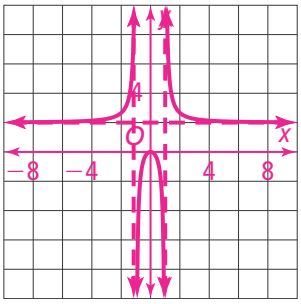

$f(x) = \frac{2x^2}{x^2-1}$ $f(x) = \frac{2}{x^2-1} + 2$; $x = \pm 1$; $y = 2$

Identify the vertical and horizontal asymptotes of each rational function.

3. $f(x) = \frac{2x^2}{4x^2-1}$ $x = \pm 0.5$; $y = 0.5$

4. $f(x) = \frac{2x^2+10x+12}{x^2-9}$ $x = \pm 3$; $y = 2$

Graph each function. Label all the horizontal and vertical asymptotes.

5.

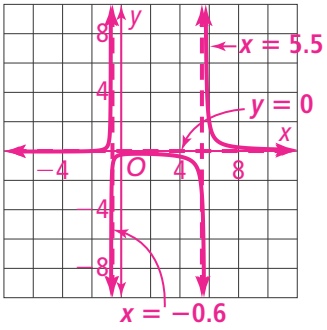

$f(x) = \frac{10x+20}{10x^2-49x-33}$

6.

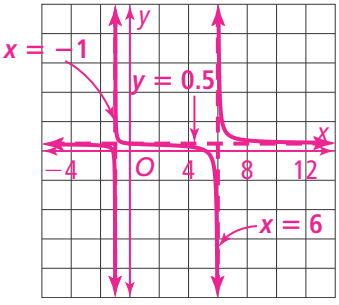

$f(x) = \frac{x^2-4x-6}{2x^2-10x-12}$

7. You start a business typing papers for students and spend $3,500 on a computer and office furniture. You estimate additional costs at $0.02 per page. Write a rational function to model the total average cost per page for the first year.

$$f(x) = \frac{0.02x + 3500}{x}$$

8.

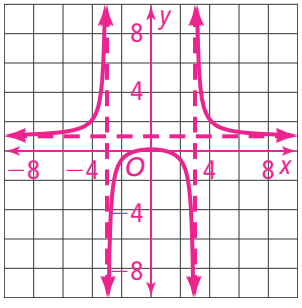

The graph of a rational function has vertical asymptotes at $x = -3$ and $x = 3$ and a horizontal asymptote at $y = 1$. Write a function that has those attributes. Then graph the function to verify that it is correct. **Sample answer:**

$$f(x) = \frac{x^2-1}{x^2-9}$$